1

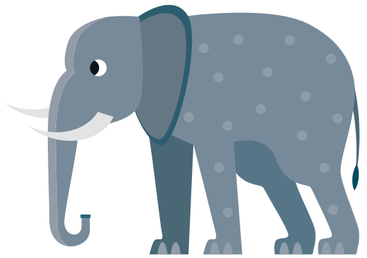

2

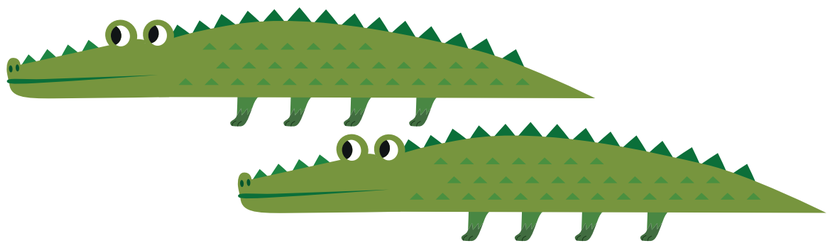

3

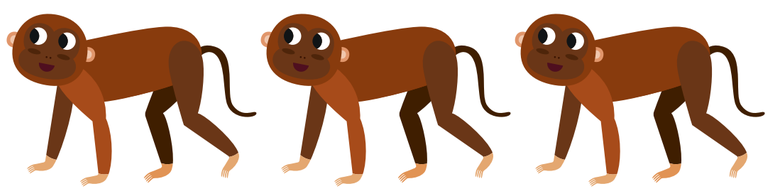

4

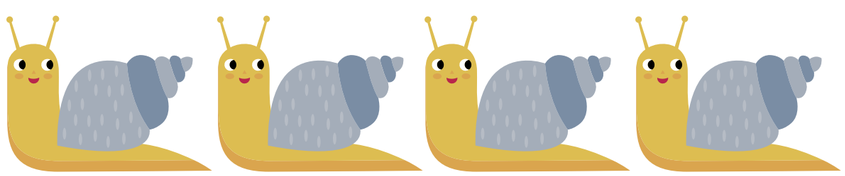

5

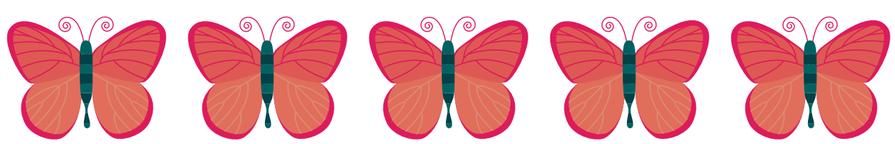

6

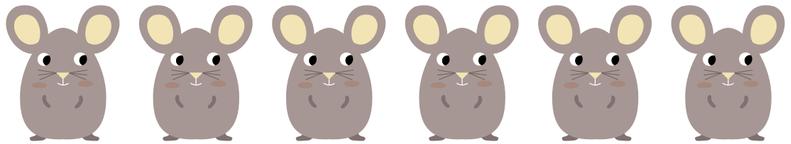

7

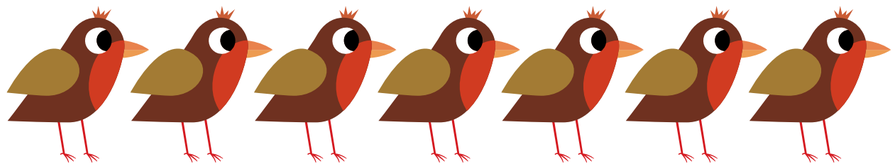

8

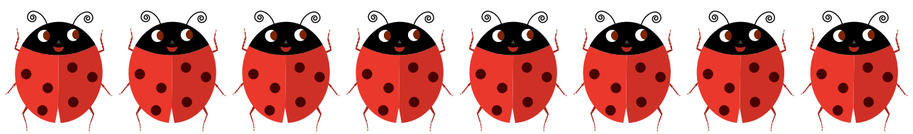

9

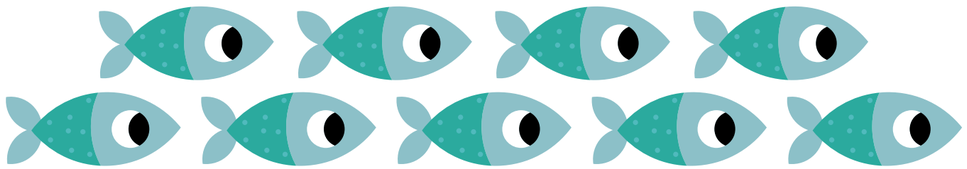

10

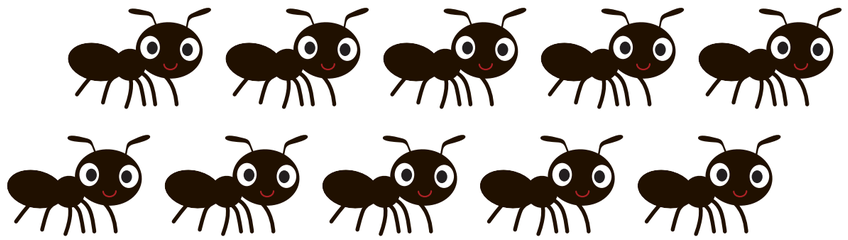

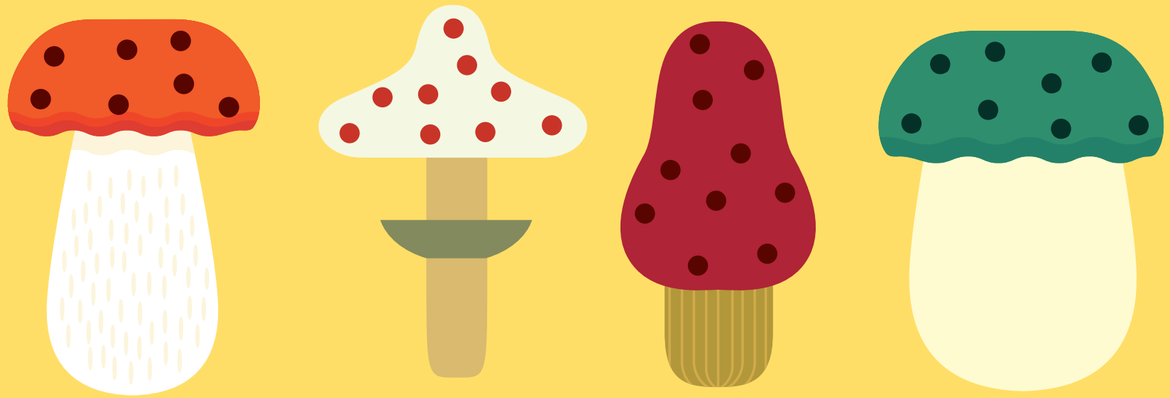

Welke paddenstoel heeft de meeste stippen? Welke de minste?

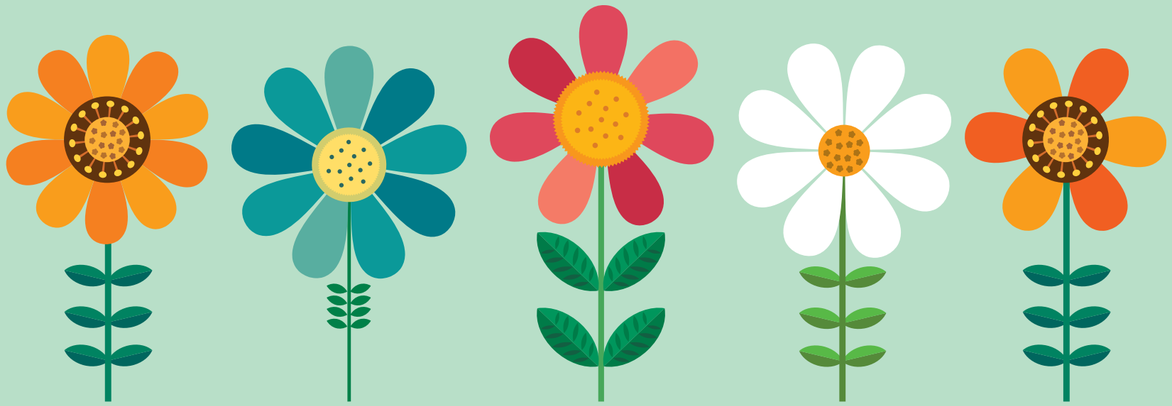

Welke bloem heeft de meeste blaadjes? Welke de minste?

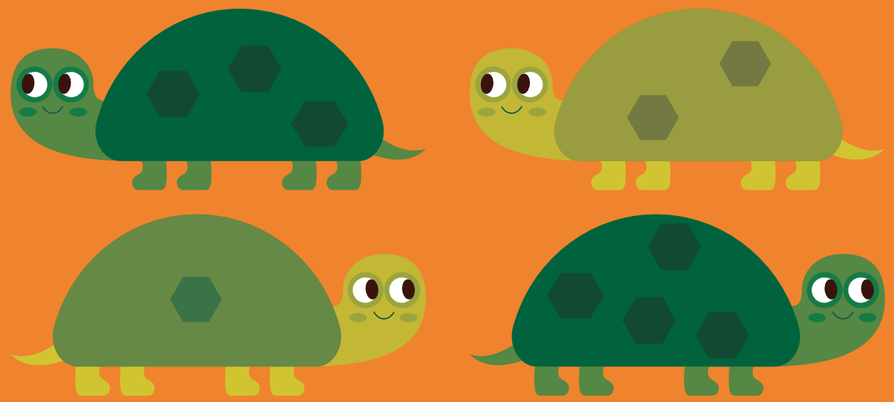

Welke schildpad heeft de meeste zeshoeken op zijn schild? Welke de minste?

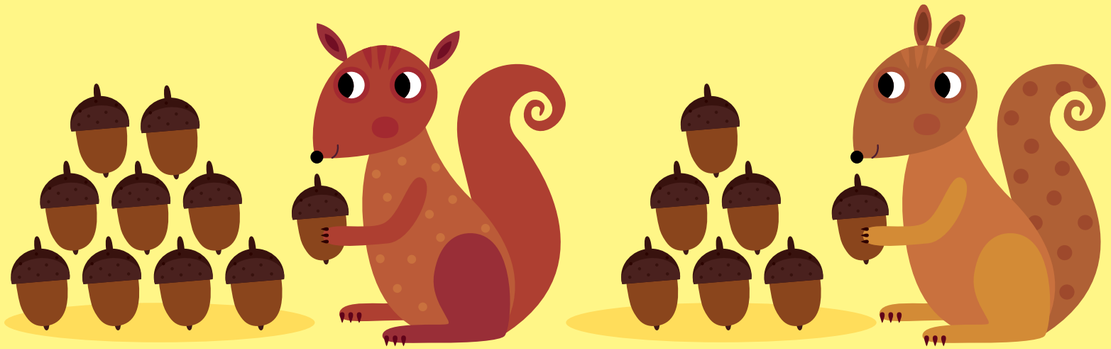

Welke eekhoorn heeft de meeste eikeltjes verzameld? Welke de minste?

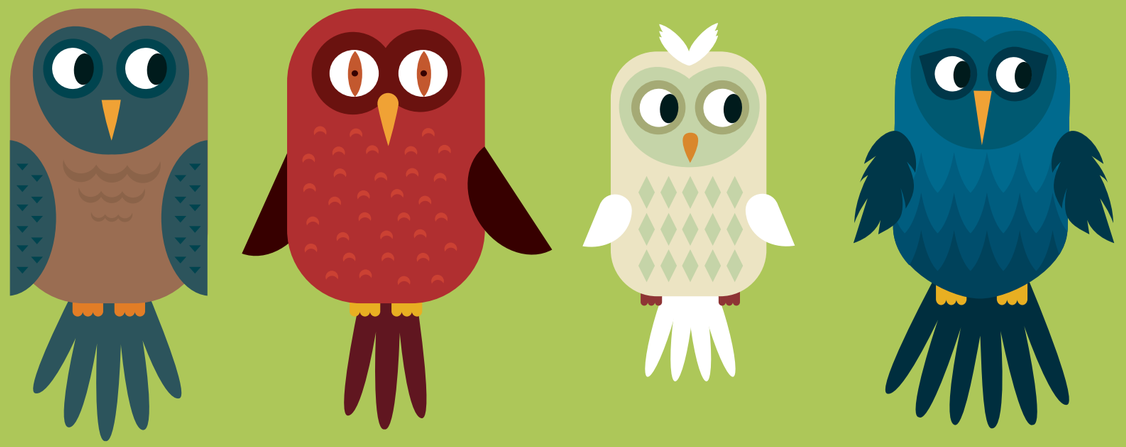

Welke staart telt de meeste veren? Welke de minste?

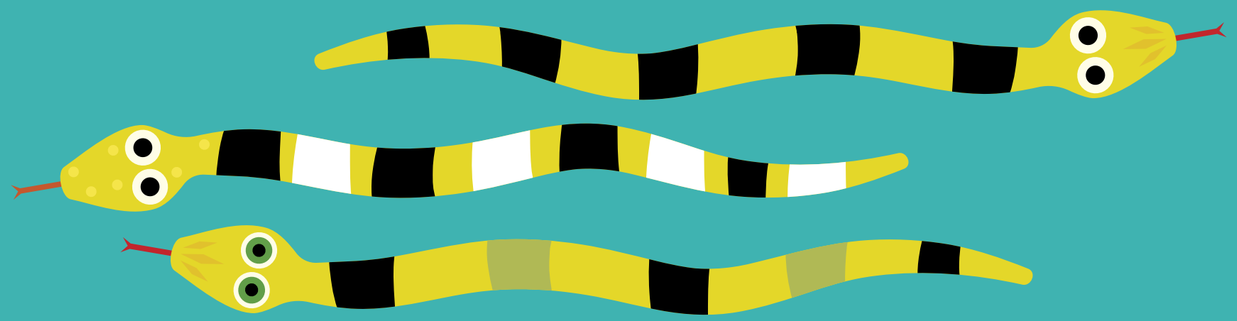

Welke slang heeft de meeste zwarte strepen? Welke de minste?