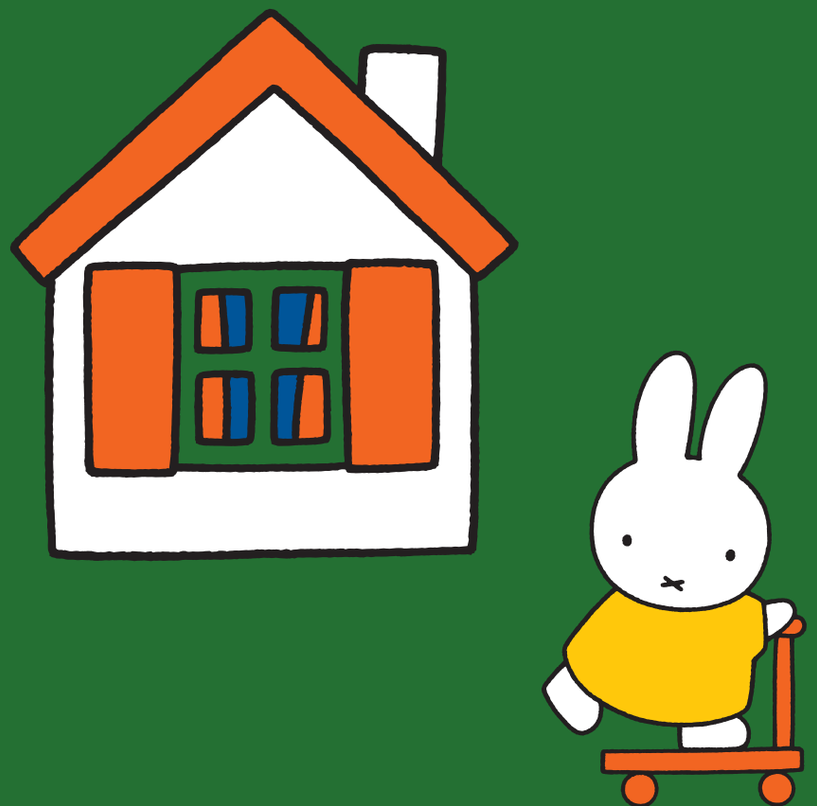

nijntje gaat op pad

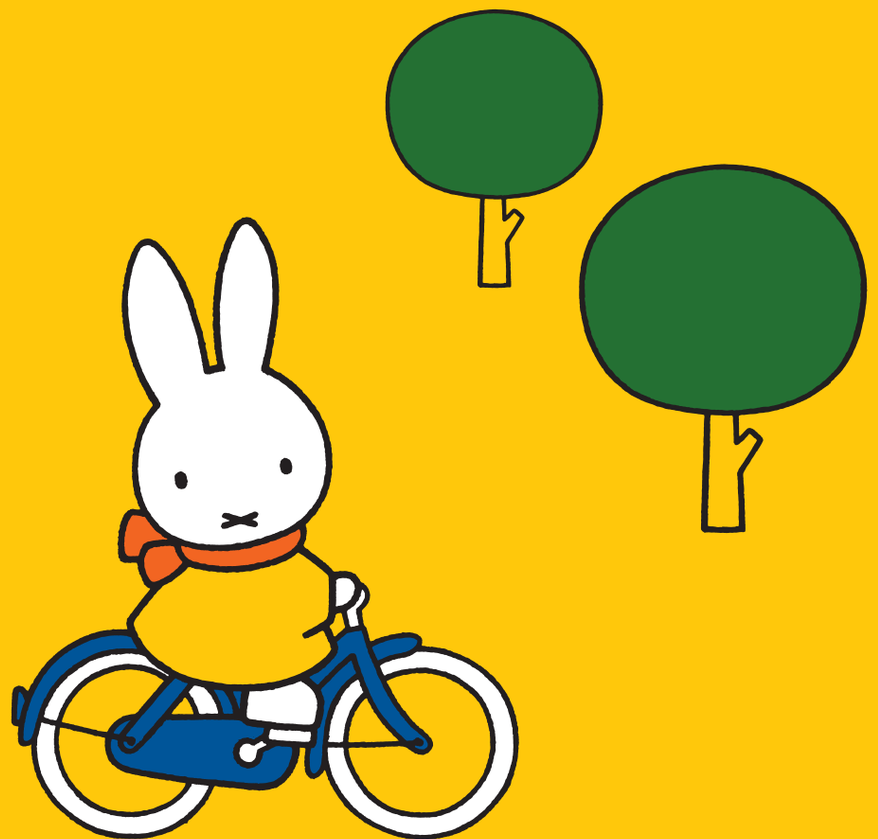

hoeveel huizen tel je?

nijntje fietst in het park

hoeveel bomen staan er?

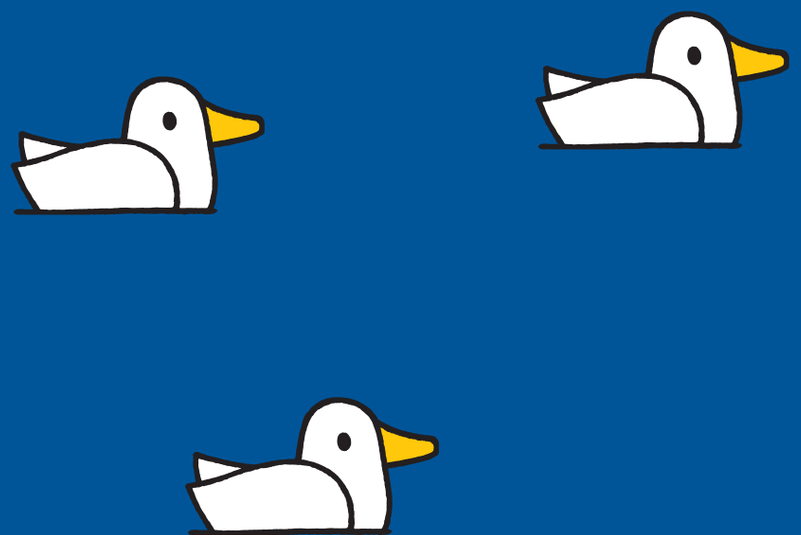

nijntje en nina zwemmen in het meer

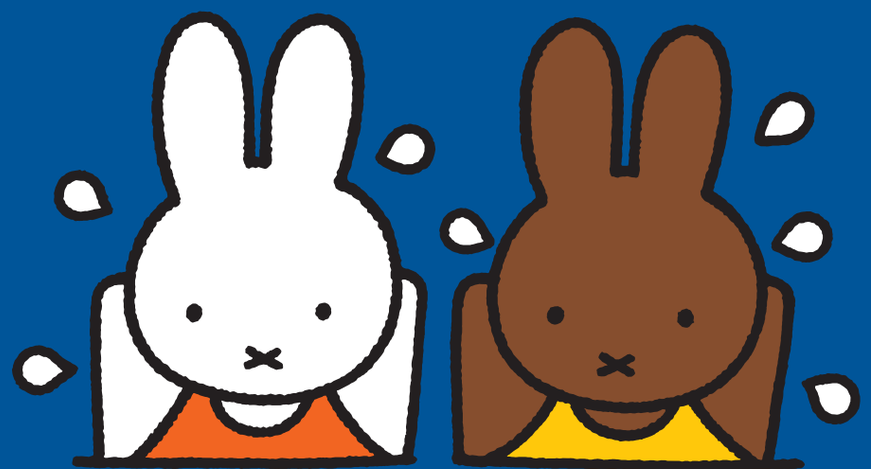

hoeveel eendjes tel je?