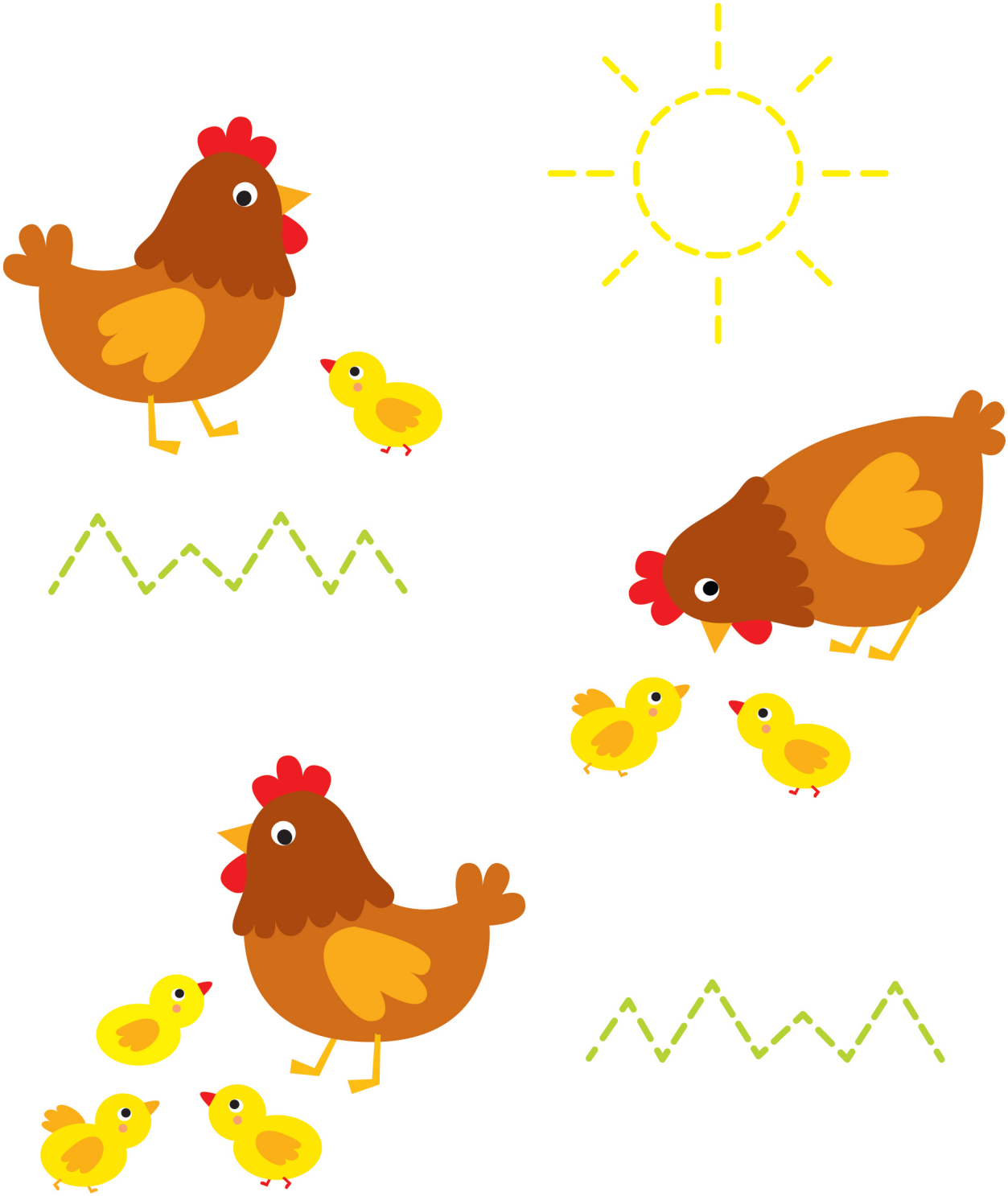

Welke kip heeft de meeste kuikentjes?
Trek er een kring rond.

Hoeveel tel je er?

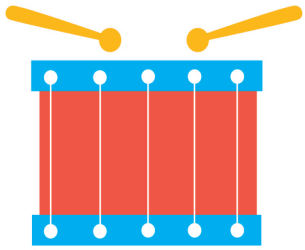

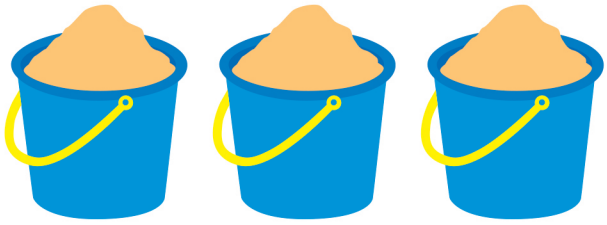

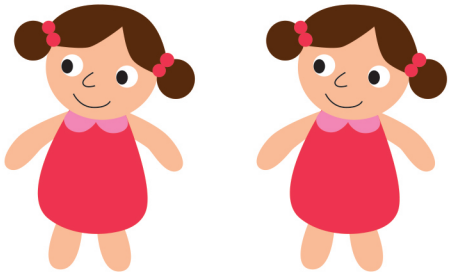

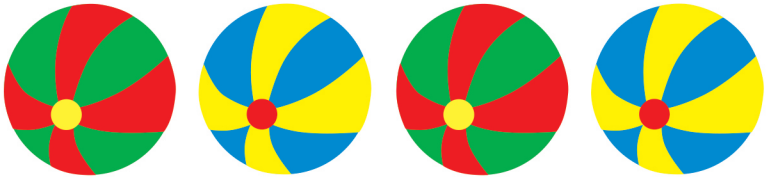

Kleur het juiste aantal bolletjes.